KINDERGARTEN

GEOMETRY
3D SHAPES

WORKBOOK 2

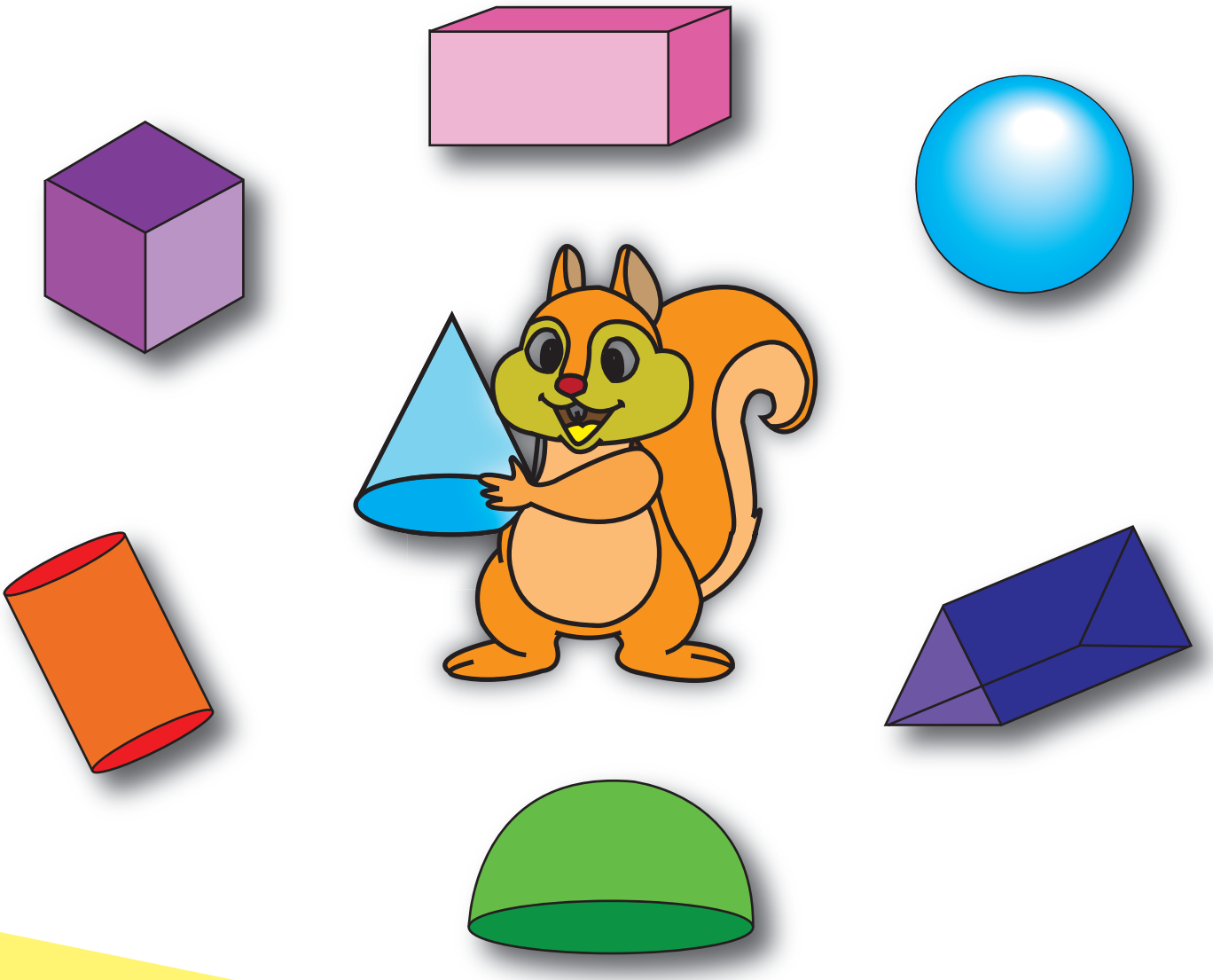

3D Shapes Chart

Date _____

Cube

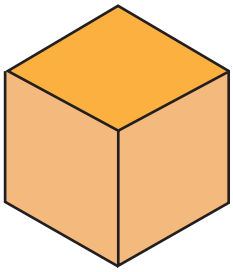

Cuboid

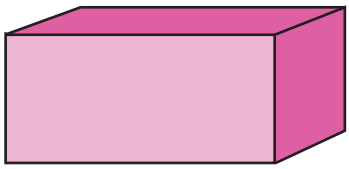

Cone

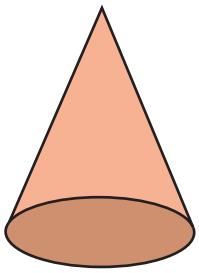

Sphere

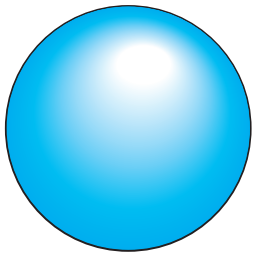

Cylinder

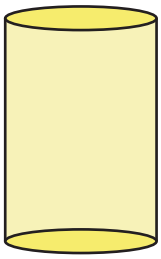

Hemisphere

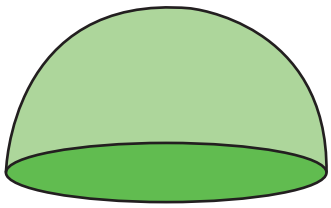

Triangular prism

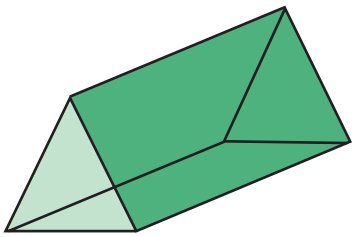

Pentagonal prism

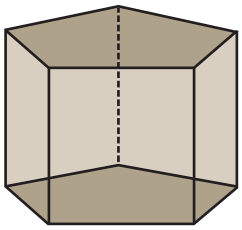

Date _____

Hexagonal prism

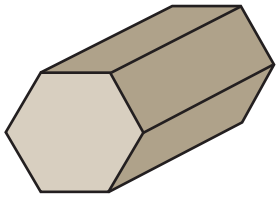

Octagonal prism

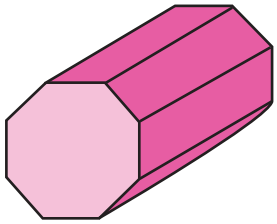

Pyramid

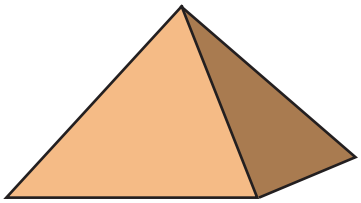

Square pyramid

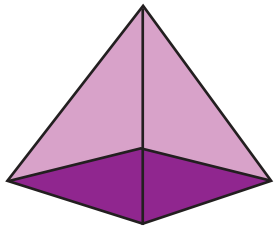

Triangular pyramid

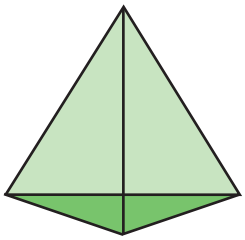

Pentagonal pyramid

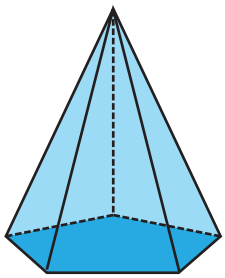

Hexagonal pyramid

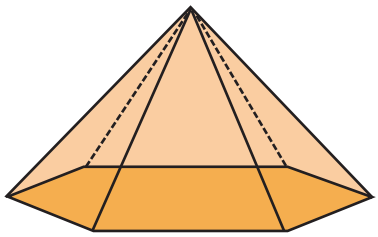

Octagonal pyramid

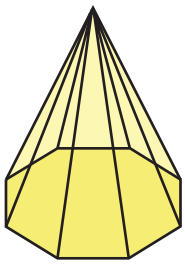

Coloring Shapes

Date _____

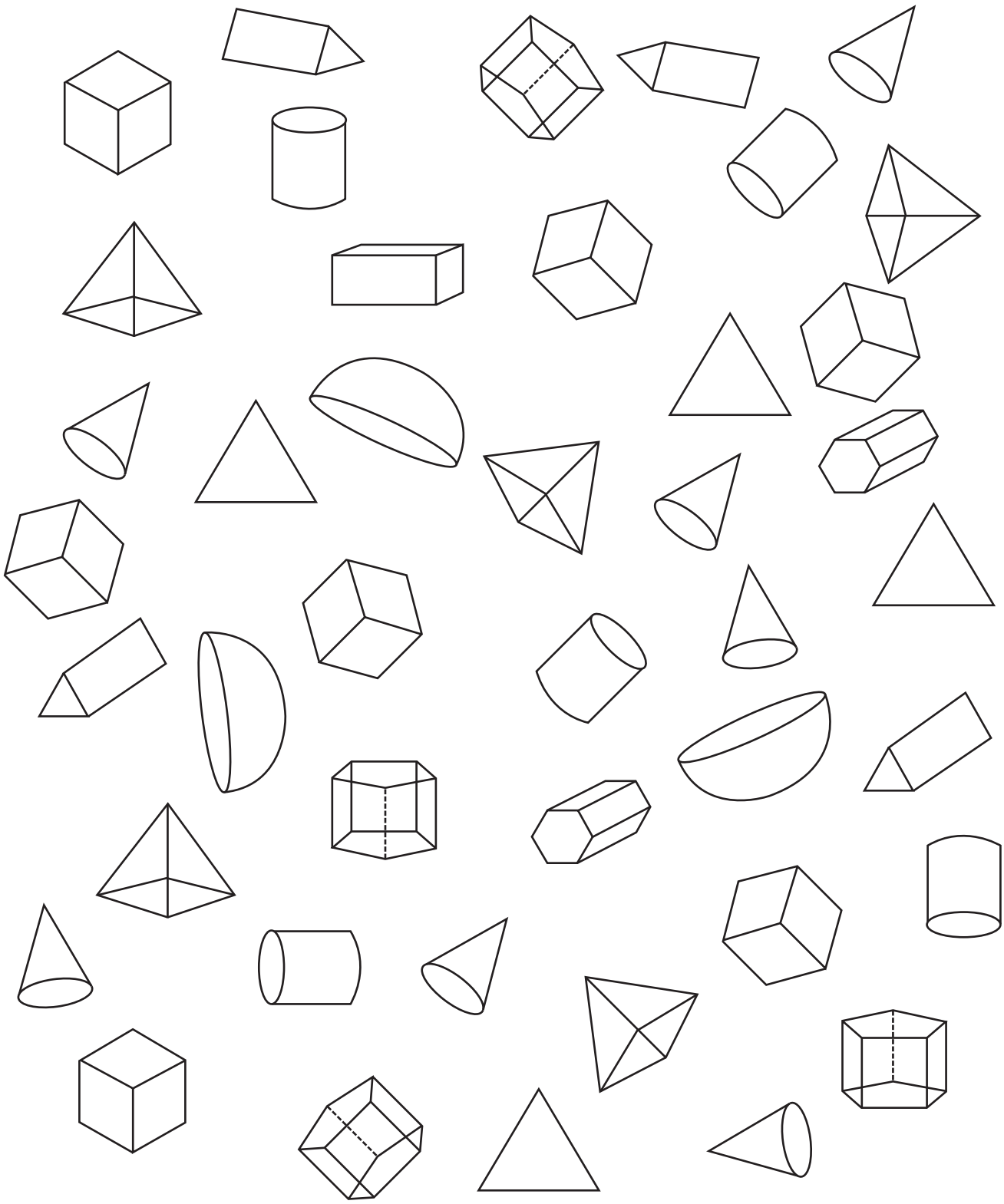

Color all triangles green and all cubes pink.

www.mathfunworksheets.com

Date _____

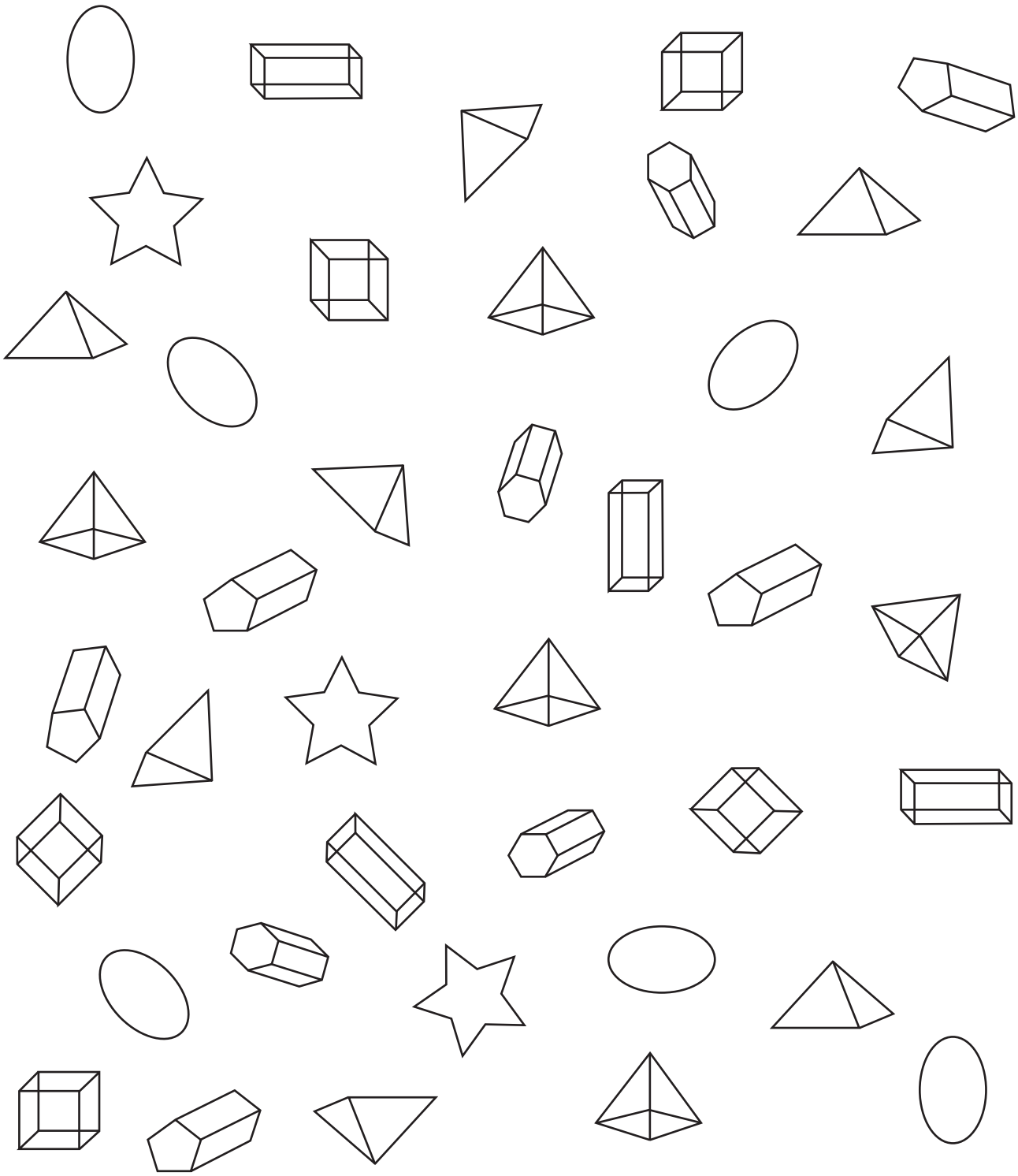

Color all ovals blue and all pyramids yellow.

www.mathfunworksheets.com

Date _____

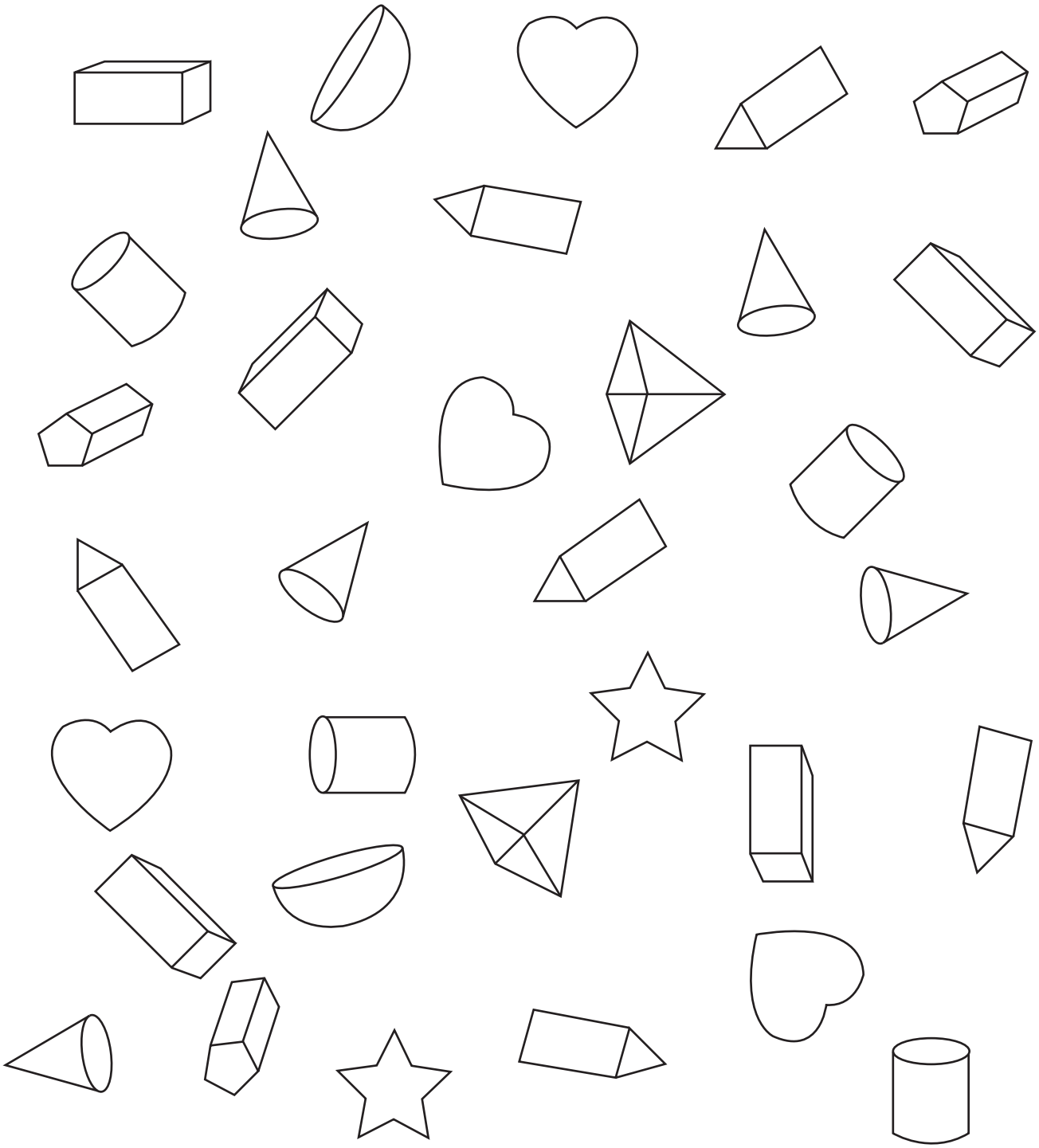

Color all cuboids red, all triangular prisms brown and all stars blue.

Date _____

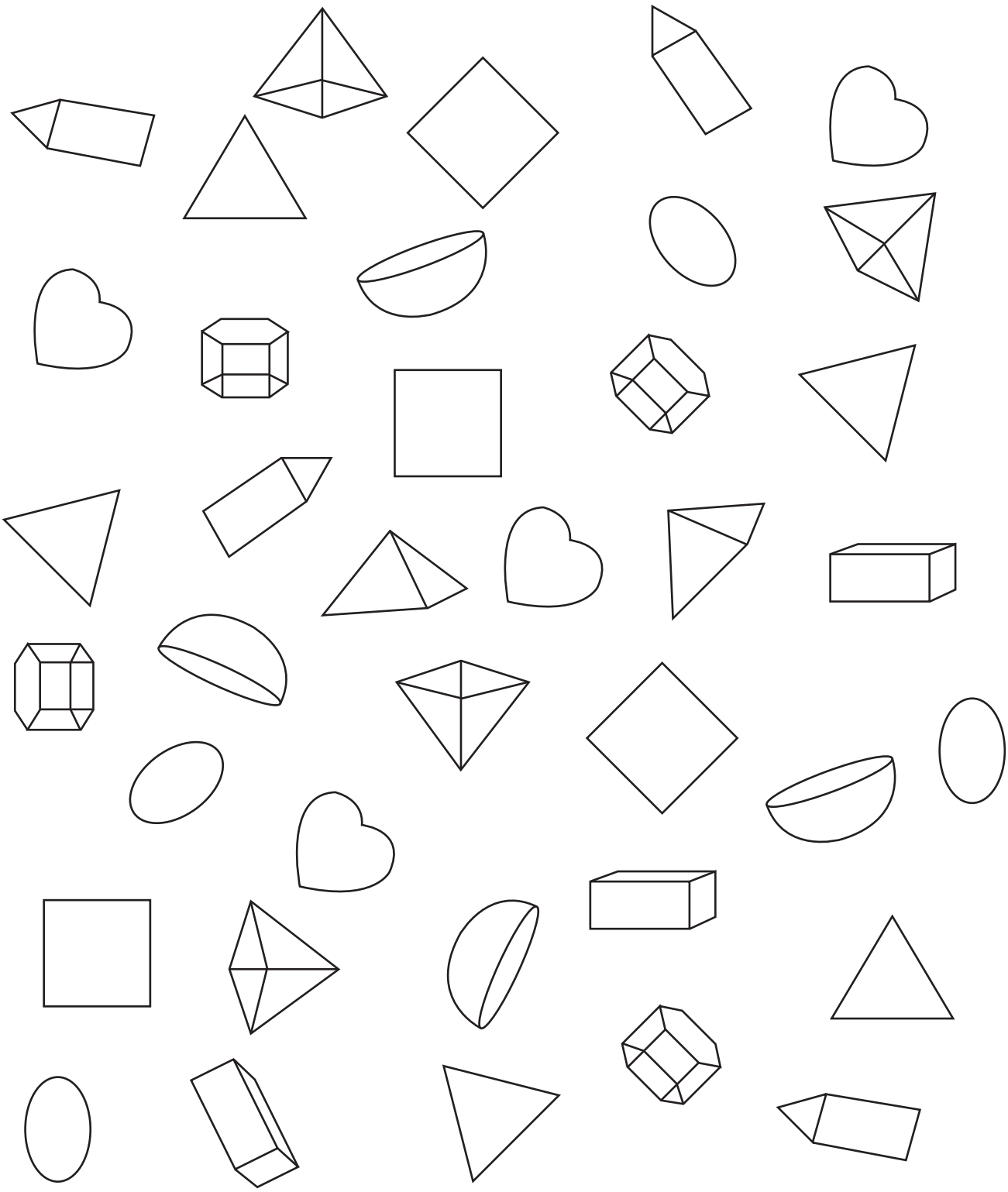

Color all 2D shapes green and all 3D shapes pink.

Date _____

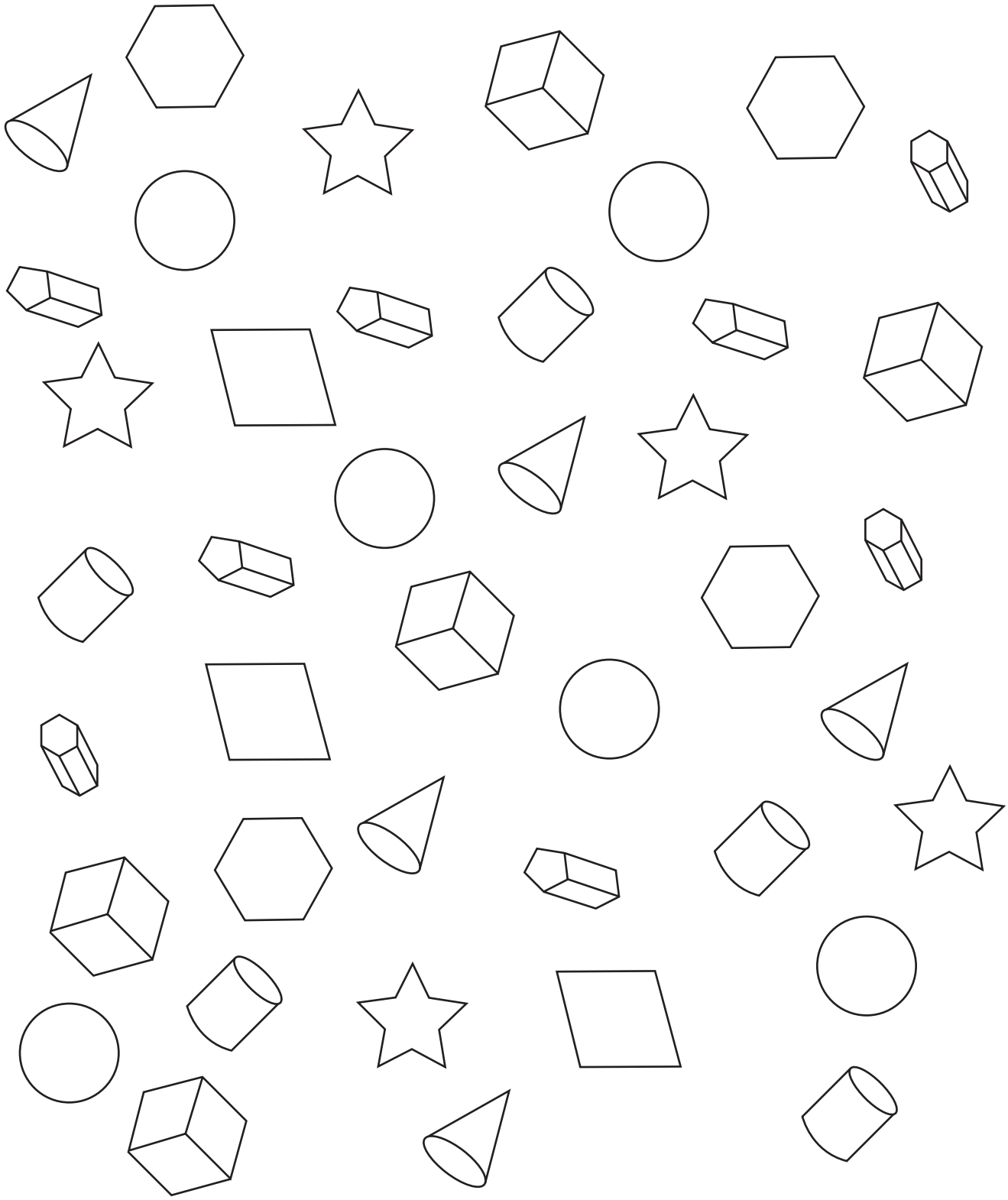

Color all 2D shapes yellow and all 3D shapes blue.

2D and 3D shapes

Date _____

Name each shape and find if they are 2D or 3D shape.

1) 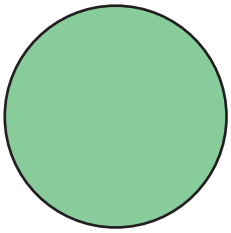

☐ 2D shape
☐ 3D shape

_____

2) 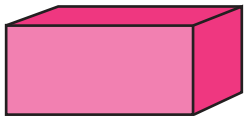

☐ 2D shape
☐ 3D shape

_____

3) 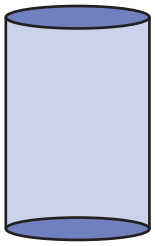

☐ 2D shape
☐ 3D shape

_____

4) 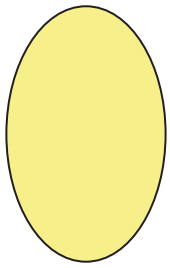

☐ 2D shape
☐ 3D shape

_____

5) 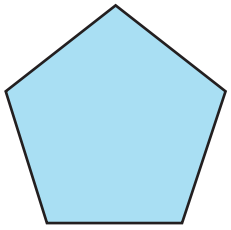

☐ 2D shape
☐ 3D shape

_____

6) 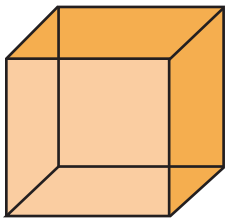

☐ 2D shape
☐ 3D shape

_____

Date _____

Name each shape and find if they are 2D or 3D shape.

1) 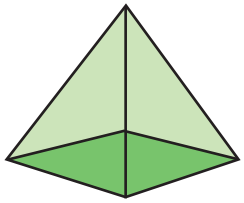

☐ 2D shape
☐ 3D shape

_____

2) 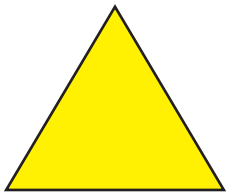

☐ 2D shape
☐ 3D shape

_____

3) 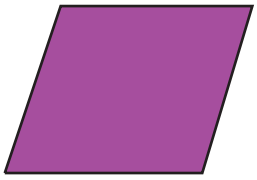

☐ 2D shape
☐ 3D shape

_____

4) 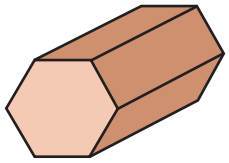

☐ 2D shape
☐ 3D shape

_____

5) 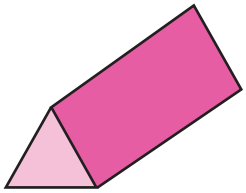

☐ 2D shape
☐ 3D shape

_____

6) 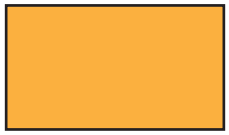

☐ 2D shape
☐ 3D shape

_____

Matching Shapes

Date _____

Match the 3D names with its respective shapes.

1)

Cylinder • • 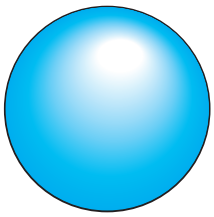

2)

Triangular prism • • 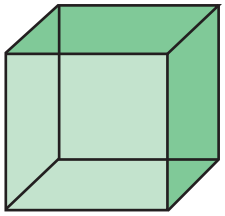

3)

Octagonal pyramid • • 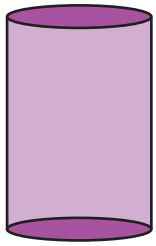

4)

Sphere • • 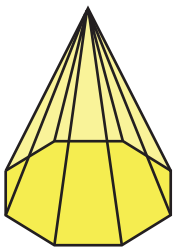

5)

Cube • • 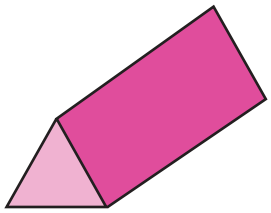

Date _____

Match the 3D names with its respective shapes.

1)

Square pyramid • • 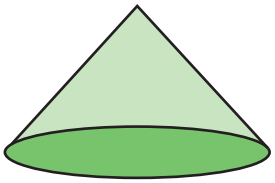

2)

Cuboid • • 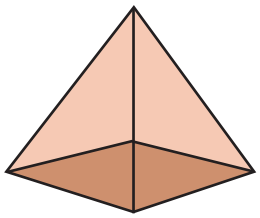

3)

Cone • • 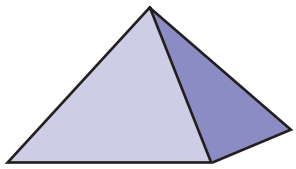

4)

Pentagonal prism • • 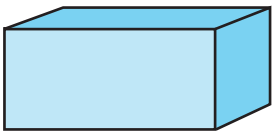

5)

Pyramid • • 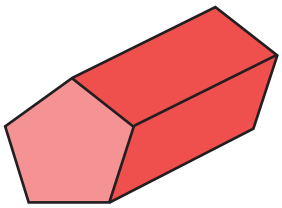

Identify Shapes

Date _____

Identify each shape and name them from the suggestions shown at the end of the page.

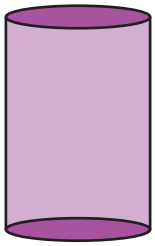

_____

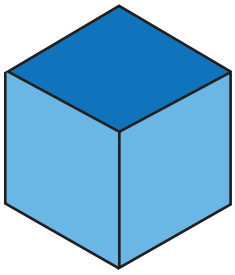

_____

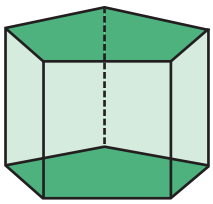

_____

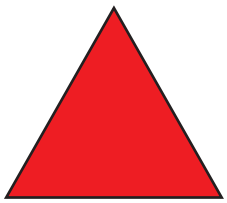

_____

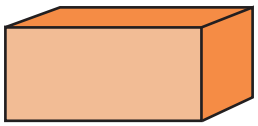

_____

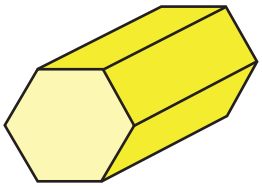

_____

Sphere *Cuboid* *Cone* *Triangle*

Pentagonal prism *Hexagonal prism*

Cylinder *Oval* *Cube*

Date _____

Identify each shape and name them from the suggestions shown at the end of the page.

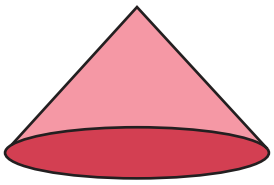

_____

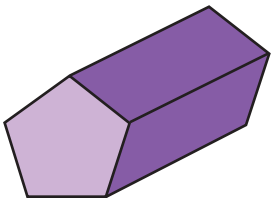

_____

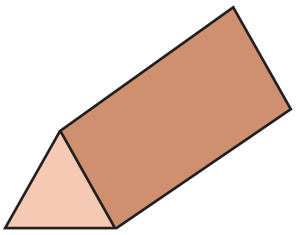

_____

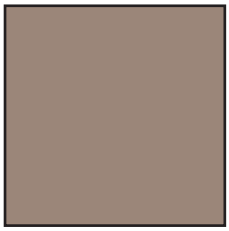

_____

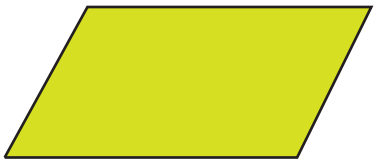

_____

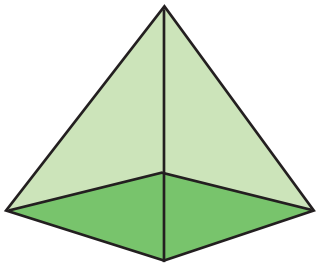

_____

Cube ***Square pyramid*** ***Cylinder***

Square

Pentagonal prism

Cone

Triangular prism

Pyramid ***Parallelogram***

Cut - Glue Activity

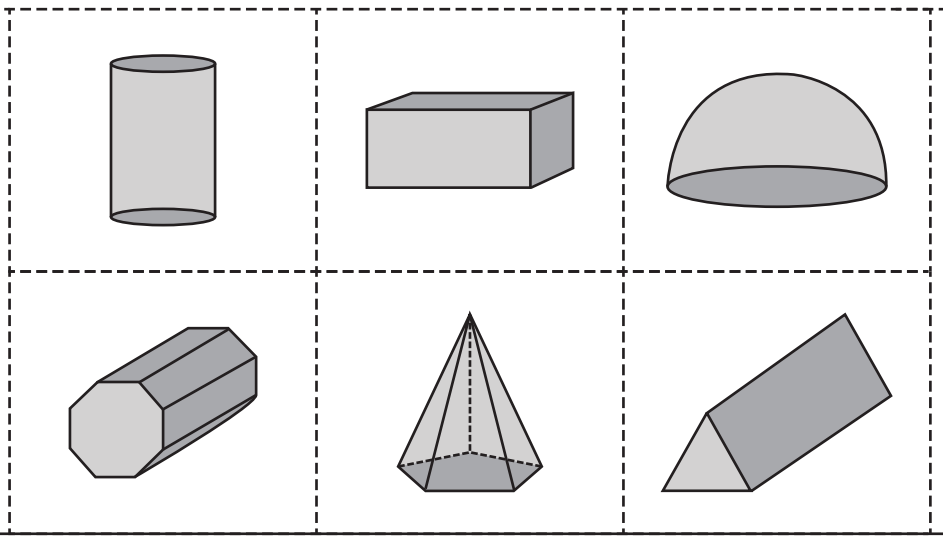

Date _____

Cut the 3D shapes from the box given at the end of the page and paste them on the correct spaces given below.

Cuboid

Triangular prism

Octagonal prism

Pentagonal pyramid

Hemisphere

Cylinder

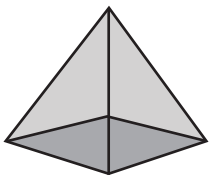

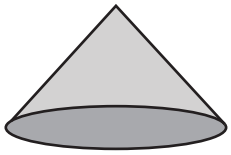

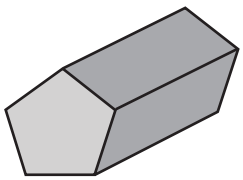

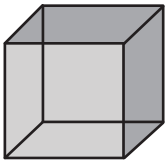

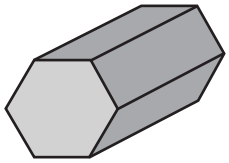

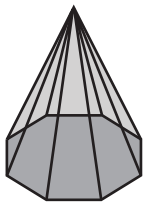

Date _____

Cut the 3D shapes from the box given at the end of the page and paste them on the correct spaces given below.

Octagonal pyramid

Cube

Square pyramid

Hexagonal prism

Pentagonal prism

Cone

Sort the Shapes

Date _____

Classify each shape as 2D or 3D shapes.

Rectangle *Pentagonal prism* *Cone* *Triangle* *Star*
Sphere *Heart* *Hexagonal prism* *Cube*
Circle *Hexagon* *Square pyramid*

2D shapes	3D shapes
1) *Rectangle*	1) *Cube*
2)	2)
3)	3)
4)	4)
5)	5)
6)	6)

www.mathfunworksheets.com

Date _____

Classify each shape as 2D or 3D shapes.

Hexagonal pyramid *Triangular prism* *Rhombus*

Cuboid *Pyramid* *Cylinder*

Quadrilateral *Octagonal pyramid*

Square

Parallelogram *Trapizoid* *Pentagon*

2D shapes	3D shapes
1) *Square*	1) *Cuboid*
2)	2)
3)	3)
4)	4)
5)	5)
6)	6)

www.mathfunworksheets.com

Matching Shapes

Date _____

Match each shape to its related real life object.

1) 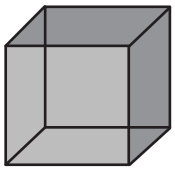

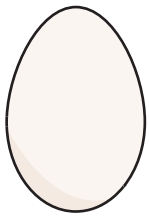

2) 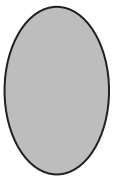

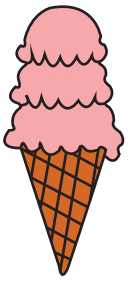

3) 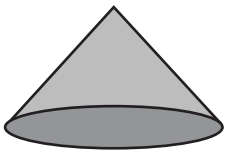

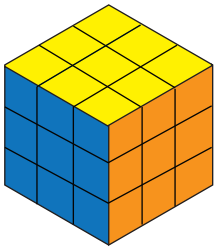

4) 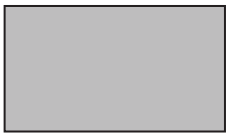

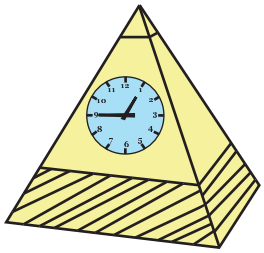

5) 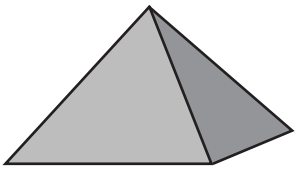

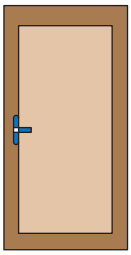

www.mathfunworksheets.com

Date _____

Match each shape to its related real life object.

1)

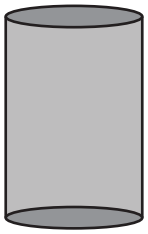

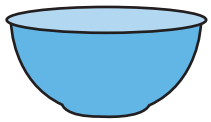

2)

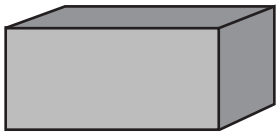

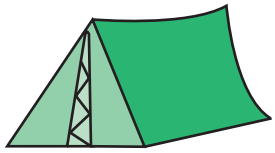

3)

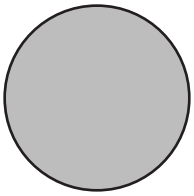

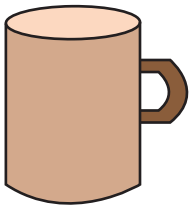

4)

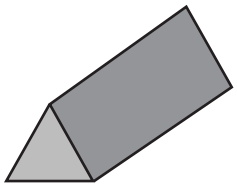

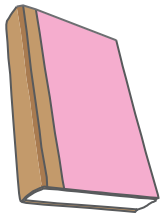

5)

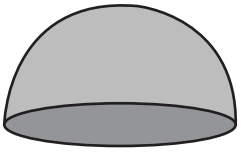

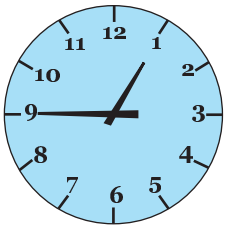

Name the Shapes

Date _____

A few real-life objects are shown below. Write the corresponding 3D names.

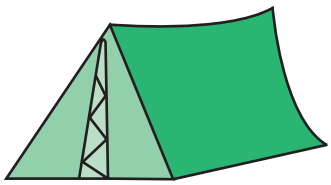

_____

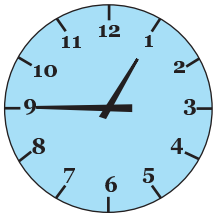

_____

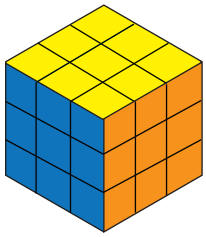

_____

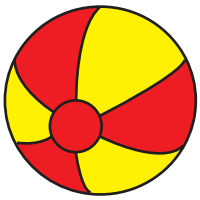

_____

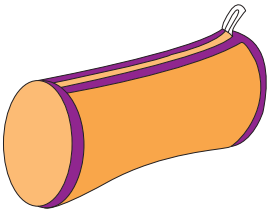

_____

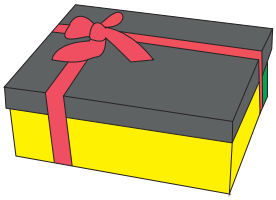

_____

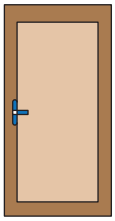

_____

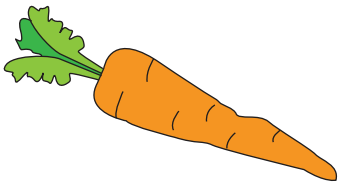

_____

www.mathfunworksheets.com

Date _____

A few real-life objects are shown below. Write the corresponding 3D names.

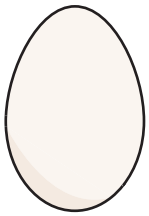

_____

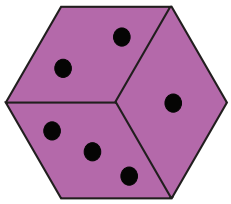

_____

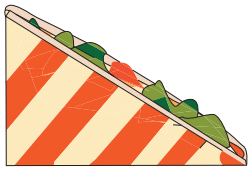

_____

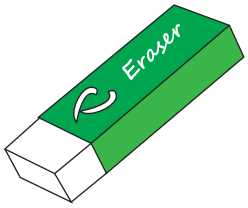

_____

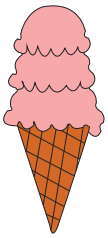

_____

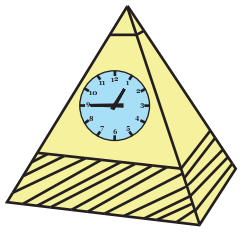

_____

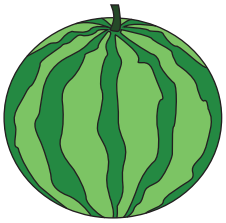

_____

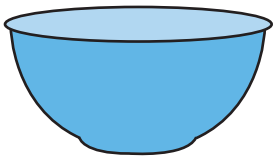

_____

Drawing Shapes

Date _____

Draw the given 3D shapes and color them.

Triangular prism	Square pyramid
Hemisphere	Octagonal prism
Pentagonal pyramid	Sphere
Hexagonal prism	Cuboid

Date _____

Draw the given 3D shapes and color them.

Cone	Rectangular prism
Hexagonal pyramid	Cylinder
Cube	Triangular pyramid
Octagonal pyramid	Pentagonal prism